Lemonade

Name _____

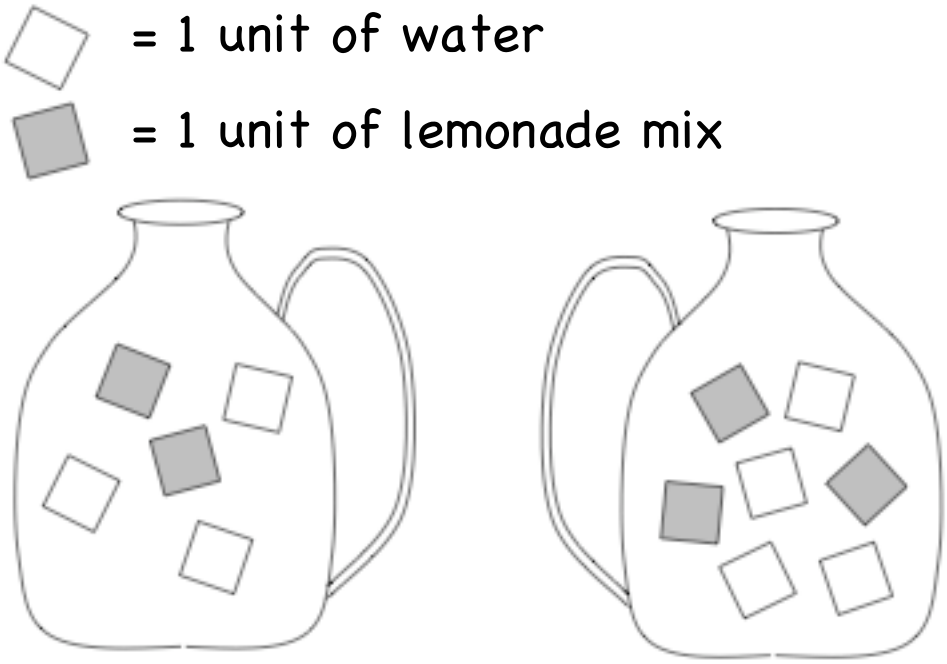

Here are two recipes to make lemonade. The containers are full.

Which container will have the stronger lemonade flavor, or will they taste the same? Explain.

Adapted from Allyn & Bacon 2007, p. 76